4th of July Counting

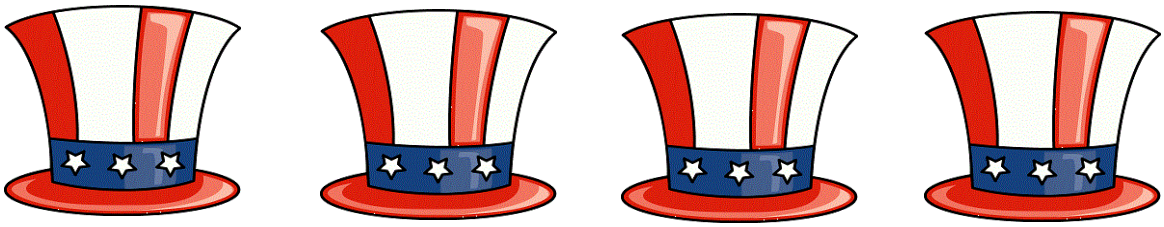

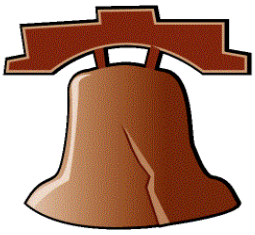

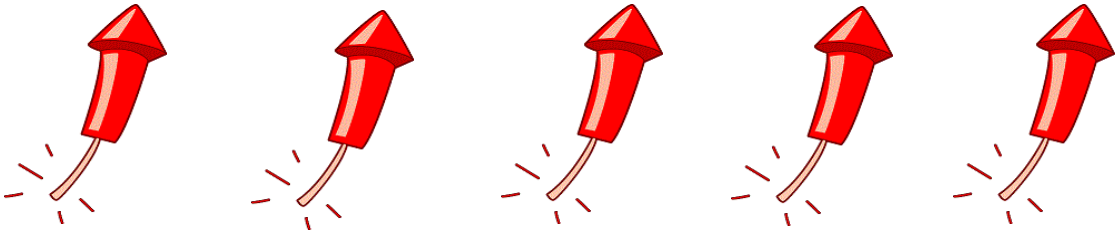

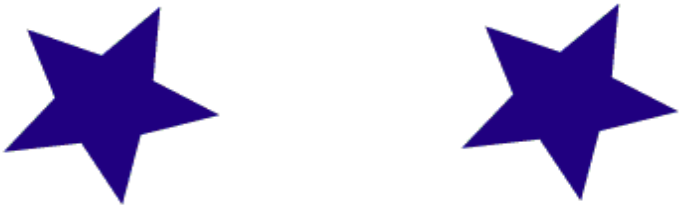

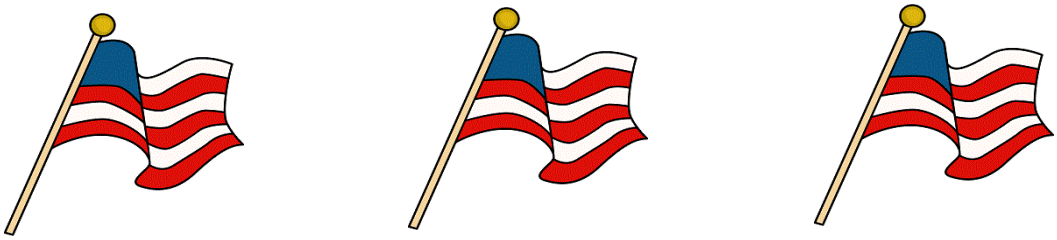

Count the objects in each row. Write the correct number of objects in the box at the end of each row.

©preschool-printable-activities.com